Reading a Pie Graph

Name:

Use the graph to solve.

Class Election Results

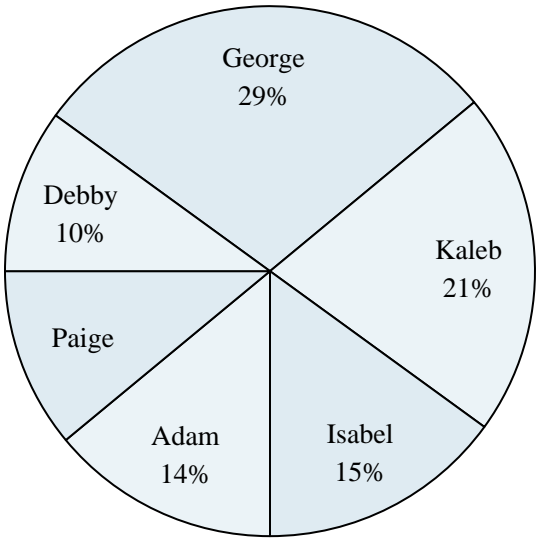

1) What percent of people voted for either George or Kaleb?

2) What percent of people voted for Isabel?

3) Which two candidates had about half the votes?

4) Who got the least number of votes?

5) Who won the election?

Favorite Pizza Topping

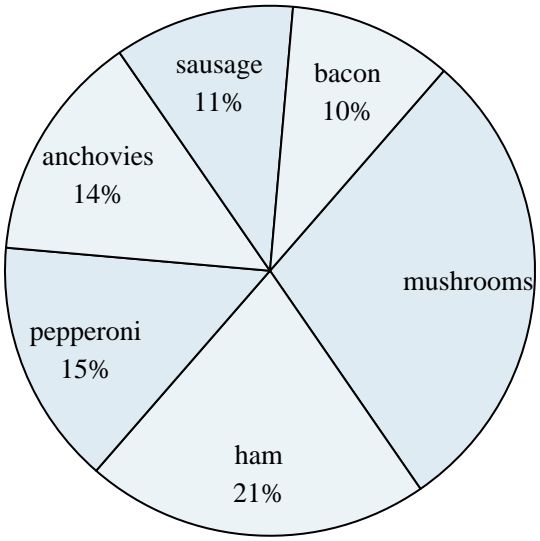

6) Which two toppings did about half the people like the best?

7) What percent of people said anchovies was their favorite?

8) Which topping was the least popular?

9) What percent of people said either mushrooms or sausage was their favorite?

10) Which topping was the most popular?

Answers

1. _____
2. _____
3. _____
4. _____
5. _____
6. _____
7. _____
8. _____
9. _____
10. _____

1-10	90	80	70	60	50	40	30	20	10	0

Reading a Pie Graph

Name: **Answer Key**

Use the graph to solve.

Class Election Results

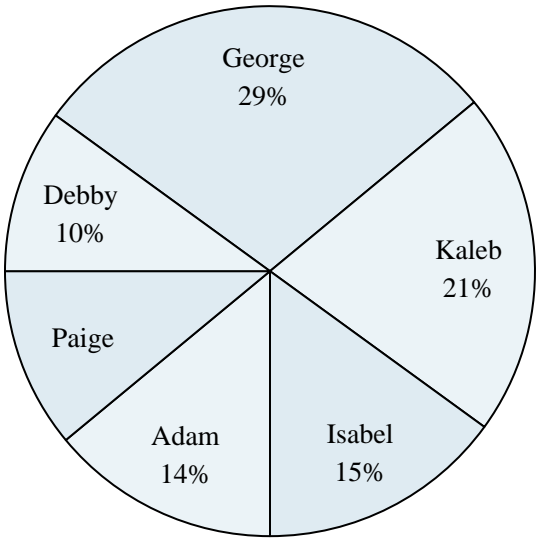

1) What percent of people voted for either George or Kaleb?

2) What percent of people voted for Isabel?

3) Which two candidates had about half the votes?

4) Who got the least number of votes?

5) Who won the election?

Favorite Pizza Topping

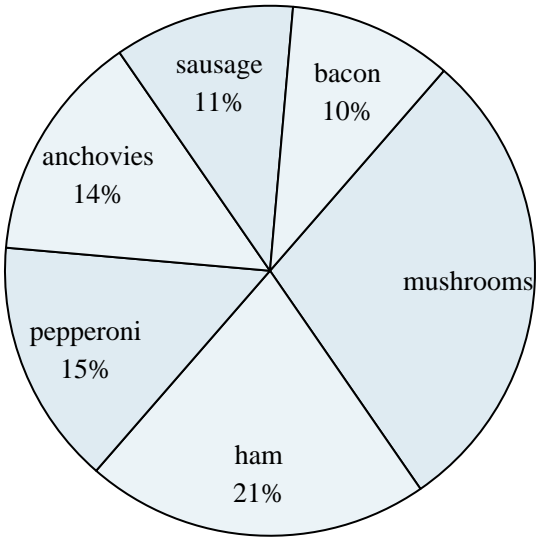

6) Which two toppings did about half the people like the best?

7) What percent of people said anchovies was their favorite?

8) Which topping was the least popular?

9) What percent of people said either mushrooms or sausage was their favorite?

10) Which topping was the most popular?

Answers

1. **50%**
2. **15%**
3. **George & Kaleb**
4. **Debby**
5. **George**
6. **mushrooms & ham**
7. **14%**
8. **bacon**
9. **40%**
10. **mushrooms**

1-10	90	80	70	60	50	40	30	20	10	0